Géométrie CM1

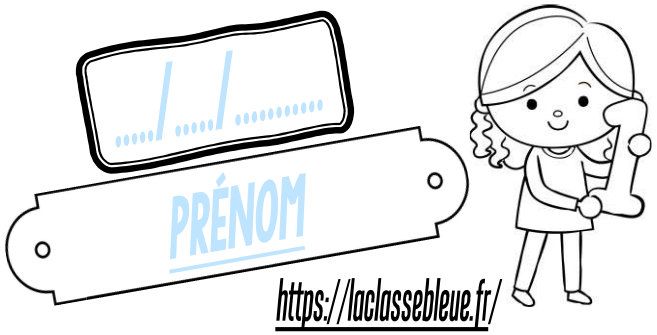

①

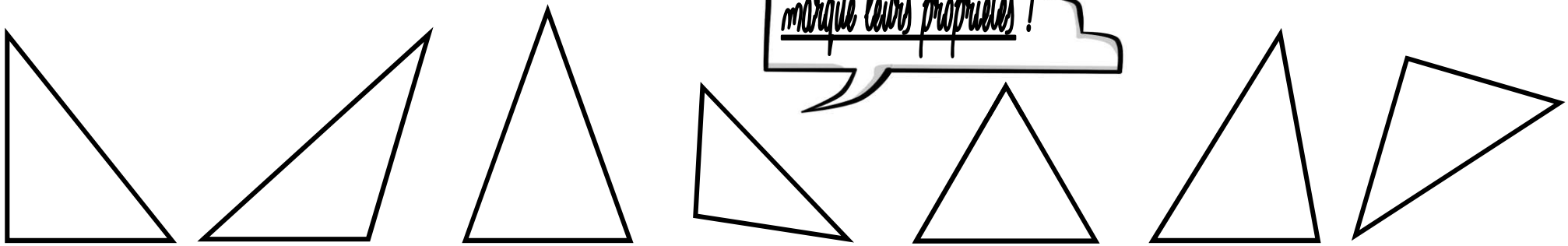

Ces figures sont-elles des triangles particuliers ?

Si oui, marque leurs propriétés !

Oui	Non	Oui	Non	Oui	Non	Oui	Non	Oui	Non	Oui	Non	Oui	Non

②

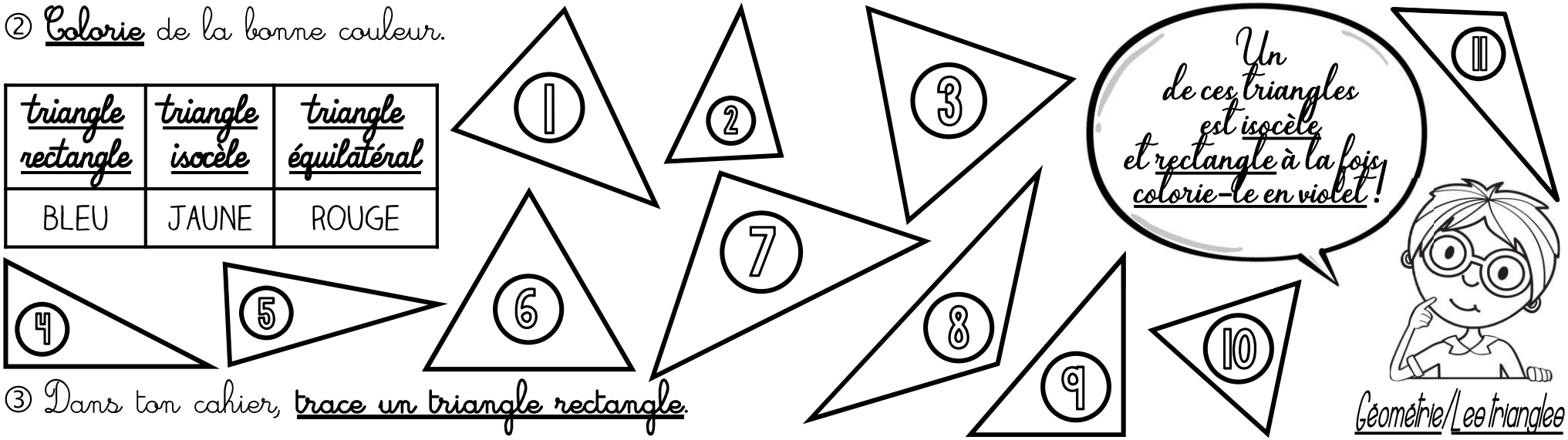

Colorie de la bonne couleur.

triangle rectangle	triangle isocèle	triangle équilatéral
BLEU	JAUNE	ROUGE

Un de ces triangles est isocèle et rectangle à la fois, colorie-le en violet !

③ Dans ton cahier, trace un triangle rectangle.