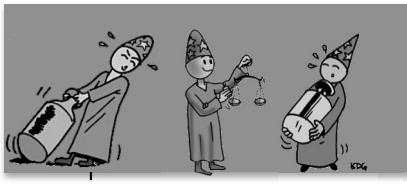

Mesures

Fiche 1

Les masses

1

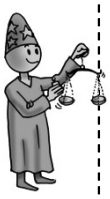

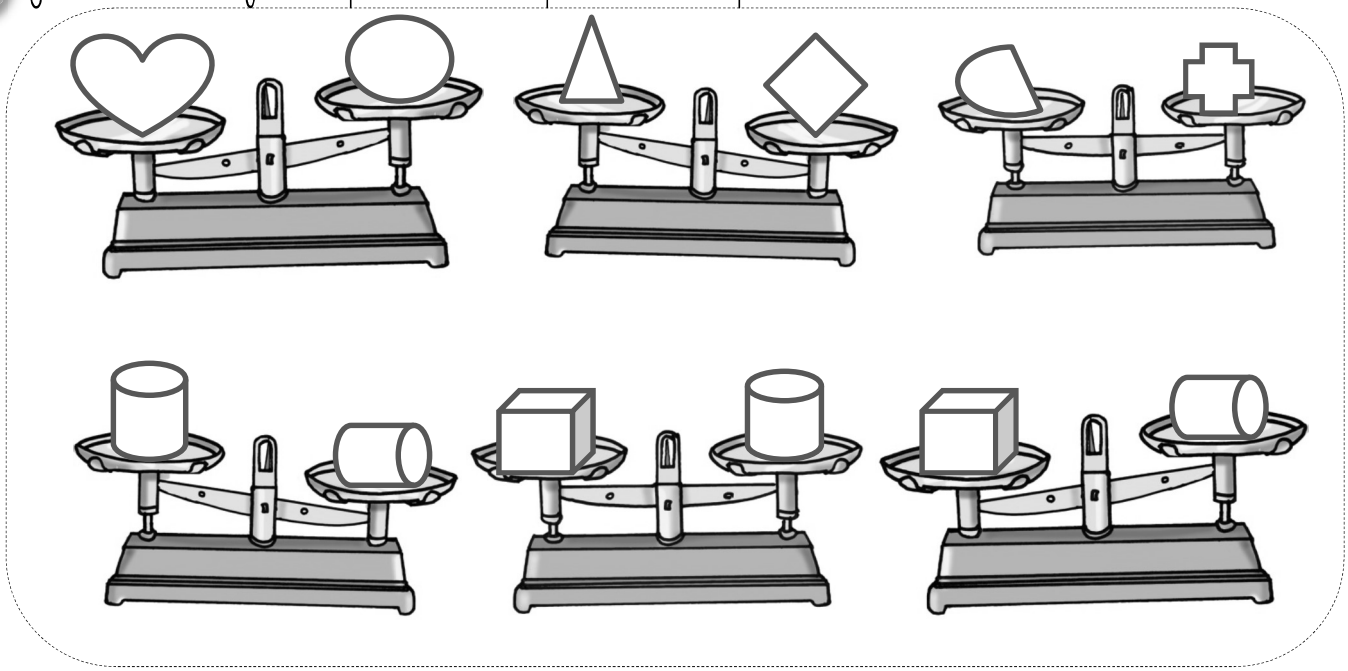

Je colorie l'objet le plus lourd quand c'est possible.

2

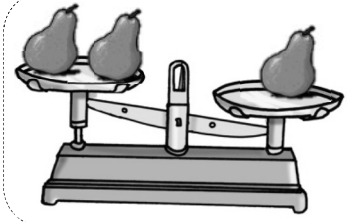

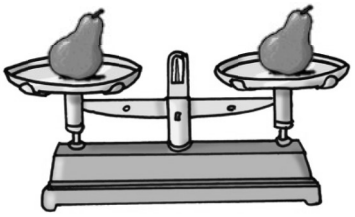

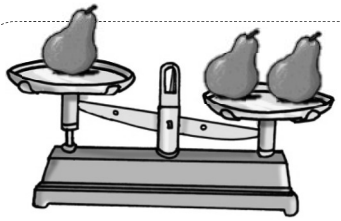

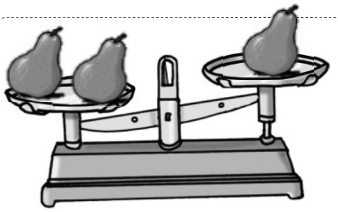

J'entoure la bonne réponse.

possible

impossible

possible

impossible

possible

impossible

possible

impossible

3

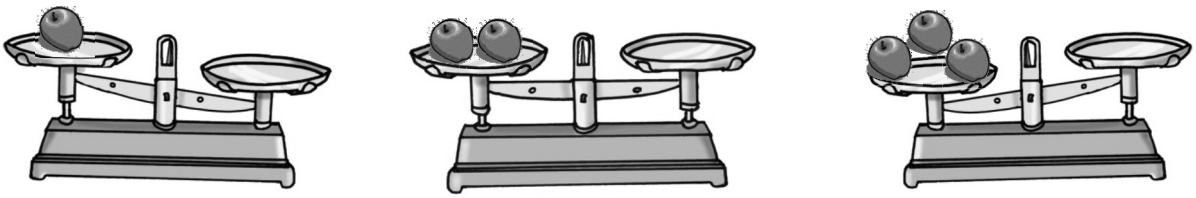

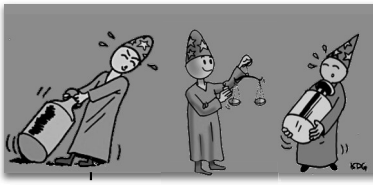

Je complète les plateaux vides en dessinant des pommes.

Mesures

Fiche 2

Les masses

1

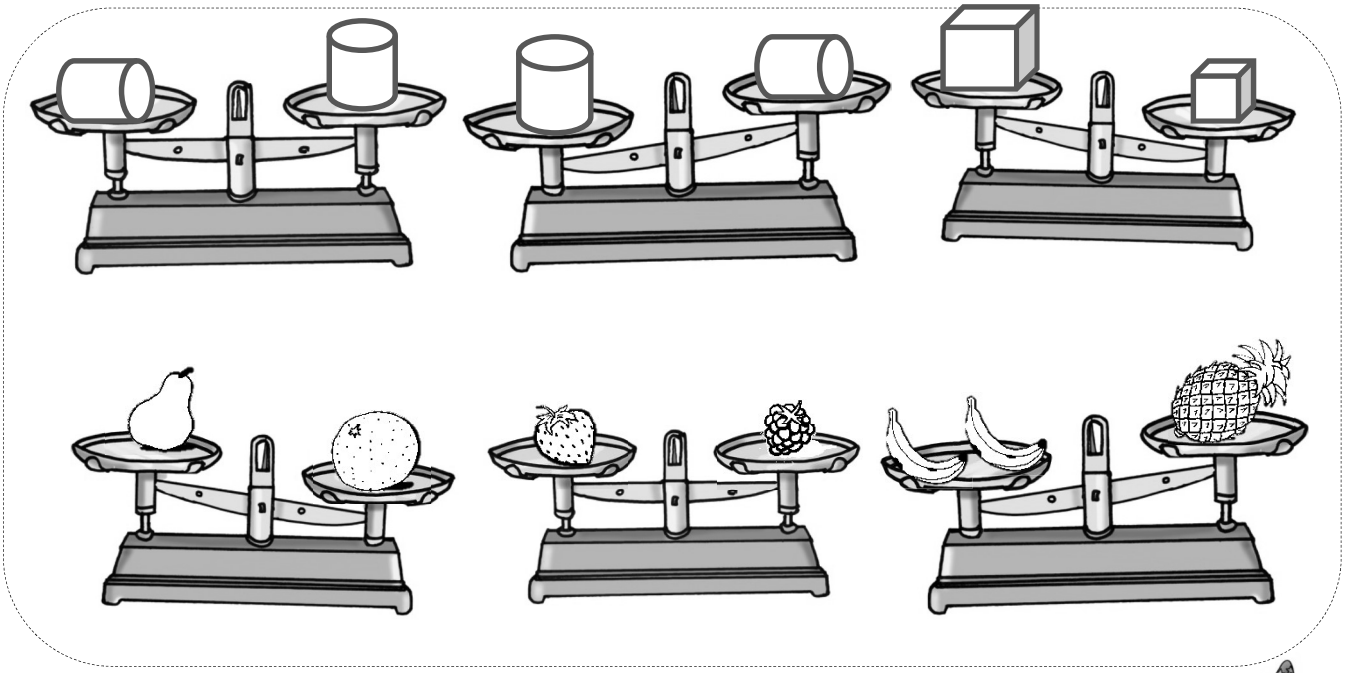

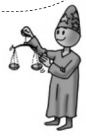

Je colorie l'objet le plus léger quand c'est possible.

2

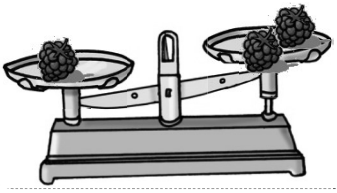

J'entoure la bonne réponse.

possible

impossible

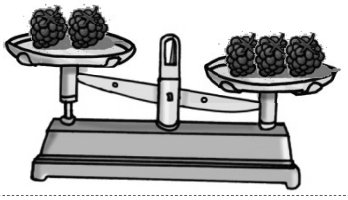

possible

impossible

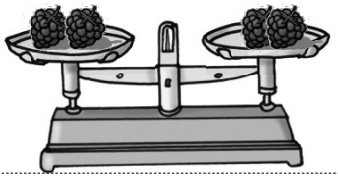

possible

impossible

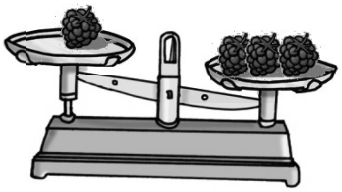

possible

impossible

3

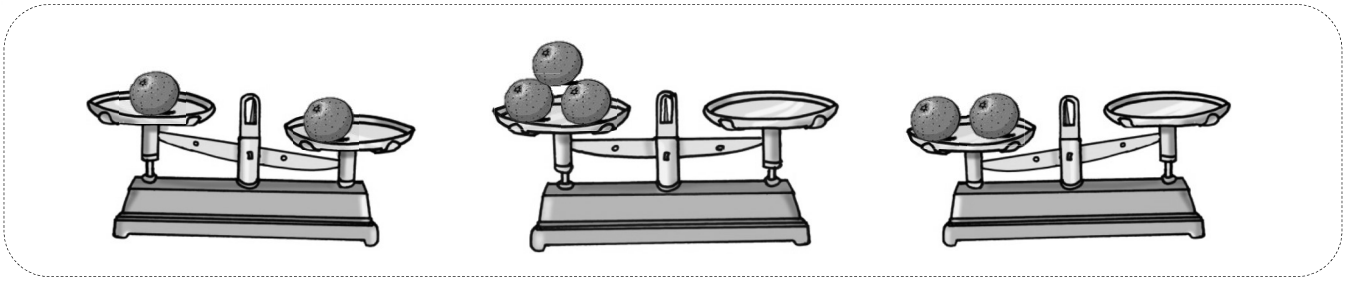

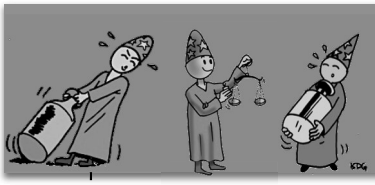

Je complète les plateaux en dessinant des oranges pour que la balance soit juste.

Mesures

Fiche 3

Les masses

1 Je colorie la bonne réponse.

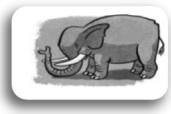	g	kg	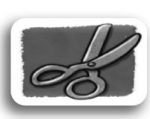	g	kg	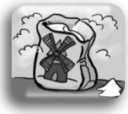	g	kg
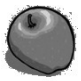	g	kg	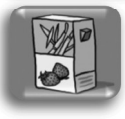	g	kg	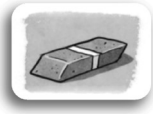	g	kg

2

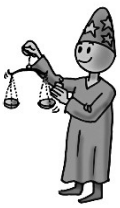

J'entoure la masse la plus vraisemblable.

Une baguette de pain	800 g	1 kg	250 g
Un bébé	8 g	3 kg	25 kg
Une pièce de 2€	3 kg	7 g	100 g
Un homme	80 kg	10 g	750 g

3

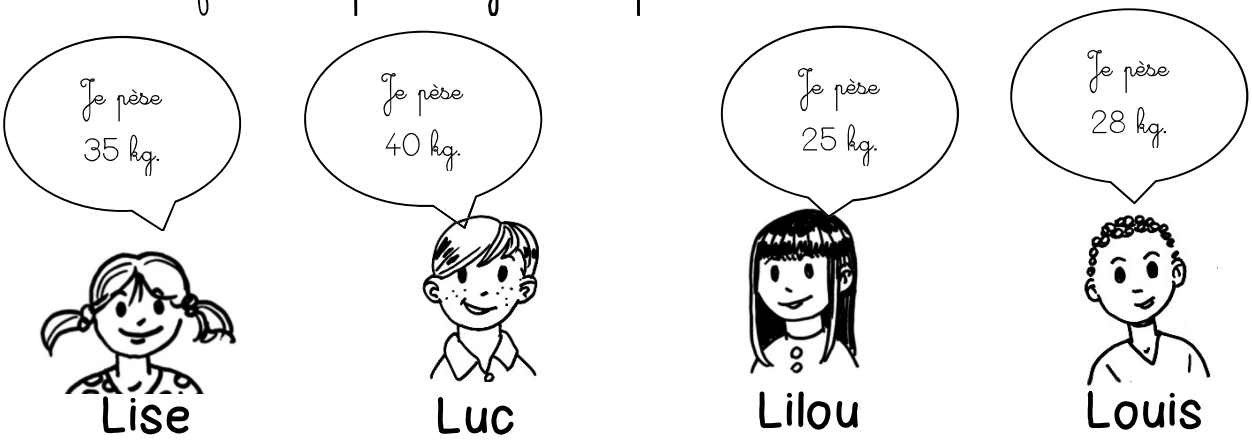

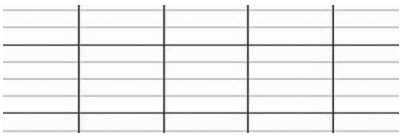

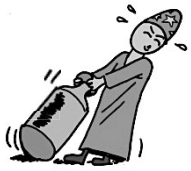

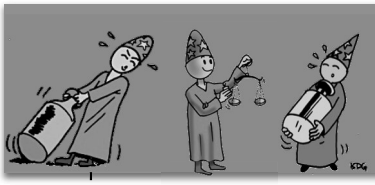

Je classe les enfants du **plus léger au plus lourd**.

Qui pèse 10 kg de moins que Lise ?

Mesures

Fiche 4

Les masses

1 Je colorie la bonne réponse.

✉	g	kg	🔑	g	kg	🐱	g	kg
🦓	g	kg	🧒	g	kg	🧴	g	kg

2 Je calcule la masse de chaque objet.

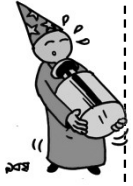

_____ g

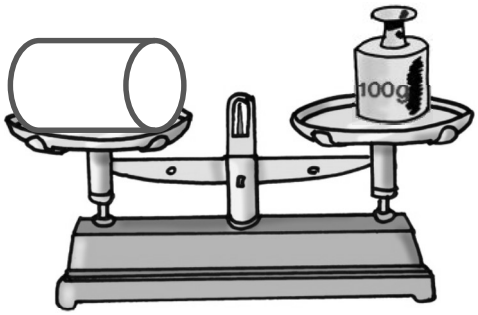

_____ g

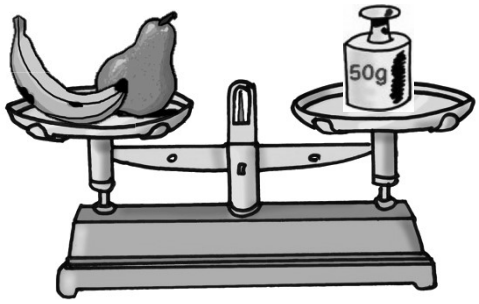

_____ g

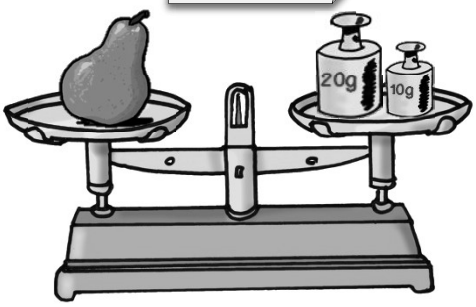

_____ g

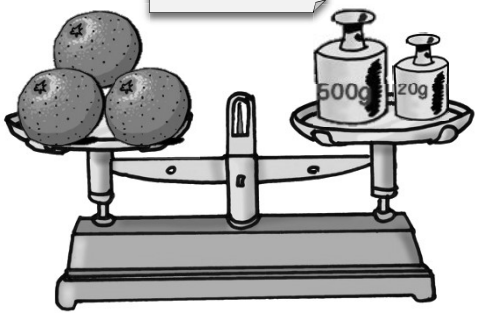

_____ g

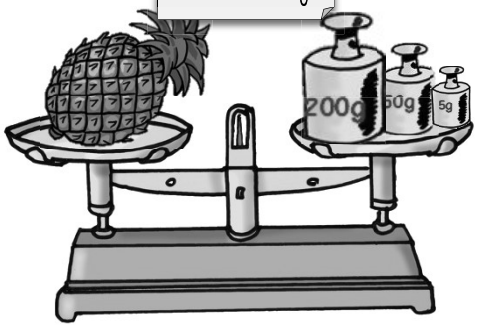

_____ g

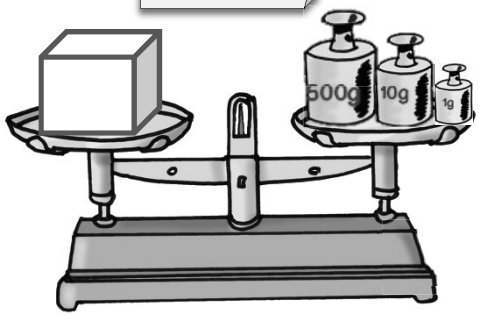

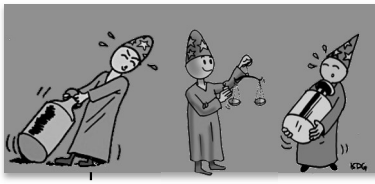

Mesures

Fiche 5

Les masses

1

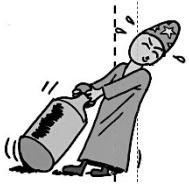

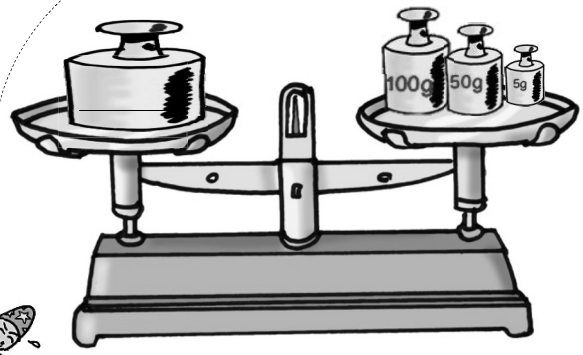

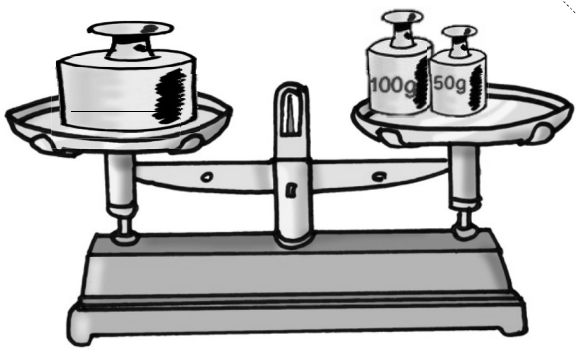

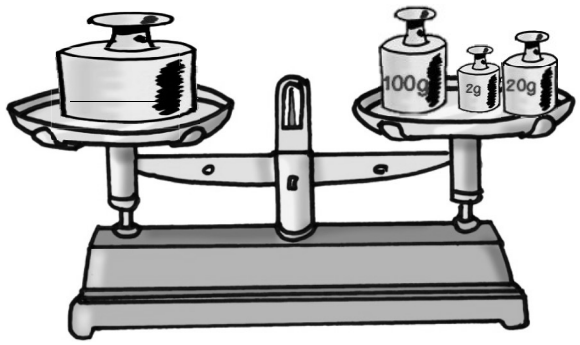

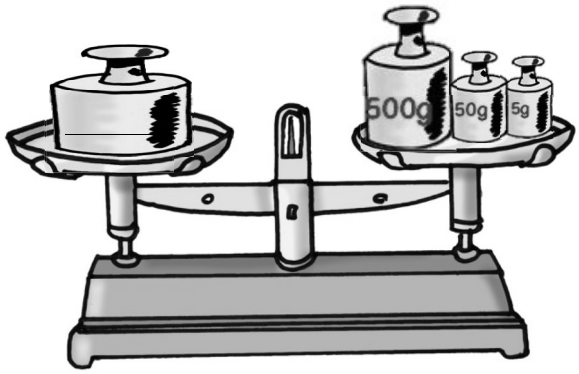

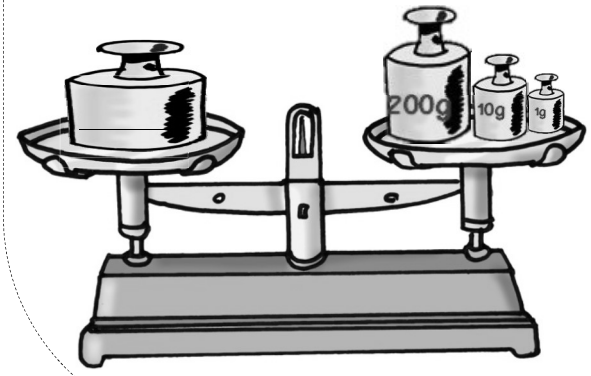

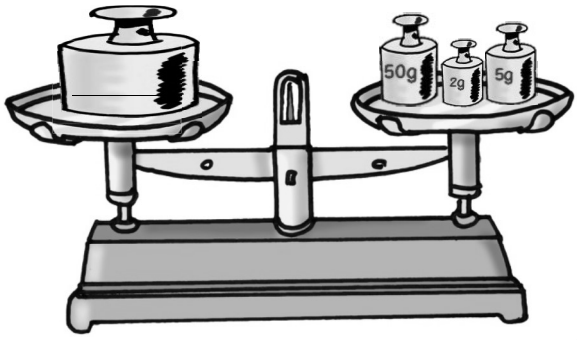

Je calcule la masse du plateau et je la note dans l'autre plateau.

2

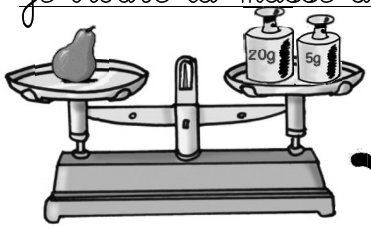

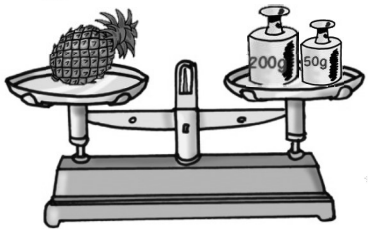

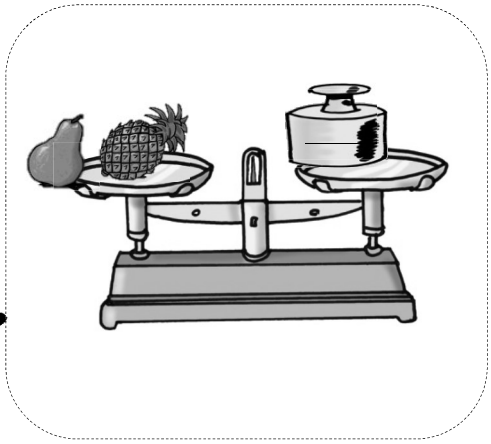

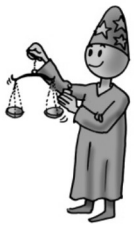

Je trouve la masse du plateau.