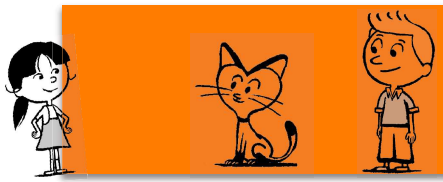

Géométrie

Fiche 3

Les solides

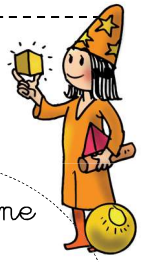

1 Je découpe puis je classe ces objets en fonction de leur forme.

cube	pavé	cylindre	pyramide	sphère	cône

2 J'entoure, dans le tableau, les objets qui peuvent rouler.

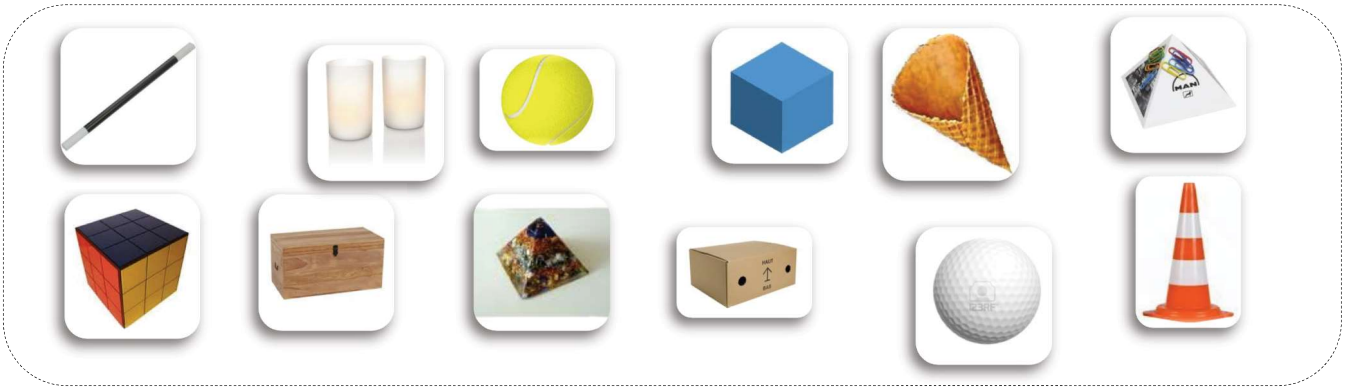

Boutdesomme.eklablog.com

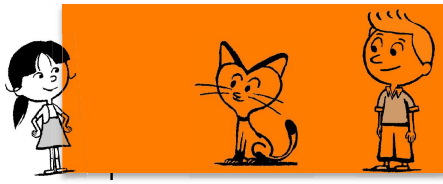

Géométrie

Fiche 4

Les solides

1

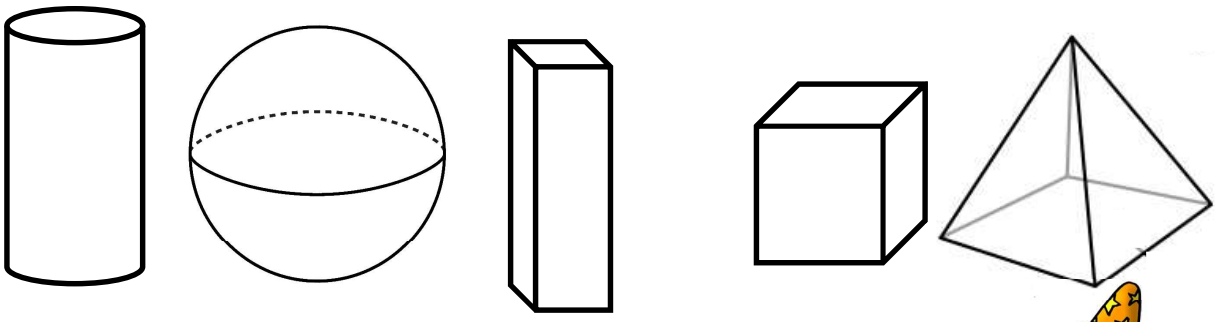

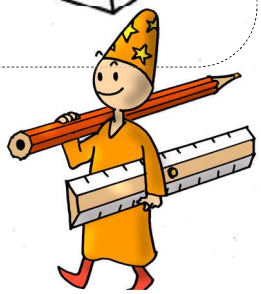

Je barre les solides qui ne roulent pas.

2 Je compte le nombre de faces de chaque solide

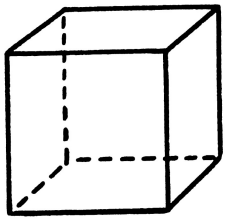

_____ faces

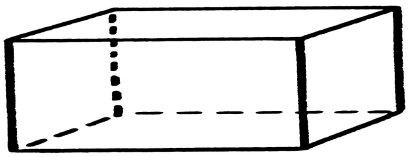

_____ faces

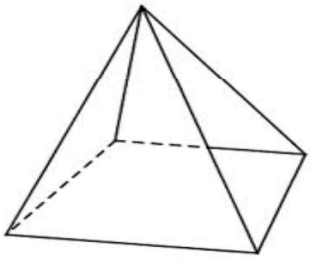

_____ faces

3 Je marque les sommets en bleu et je compte leur nombre pour chaque solide.

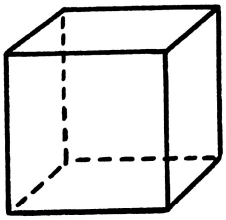

_____ sommets

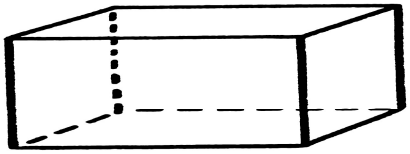

_____ sommets

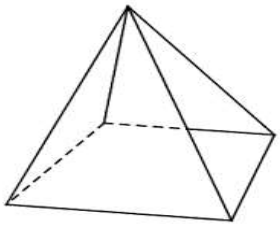

_____ sommets

Boutdegomme.eklablos.com