
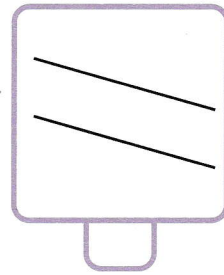

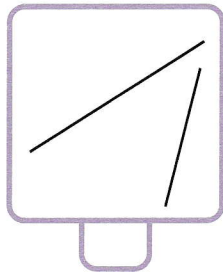
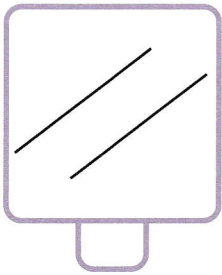
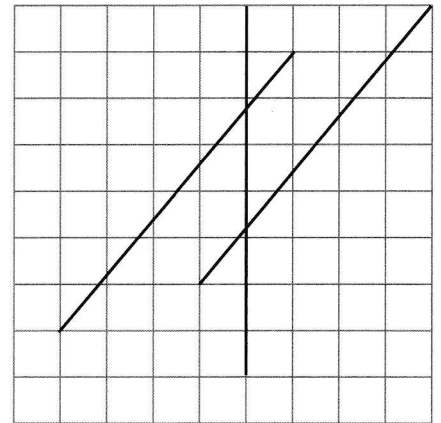
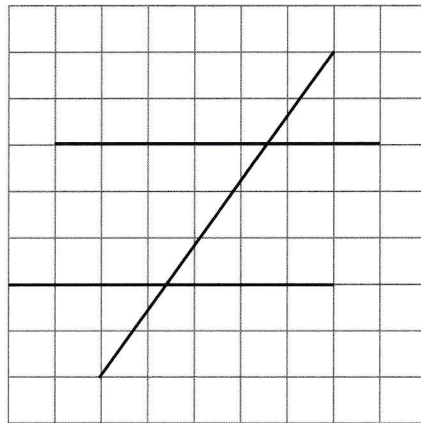
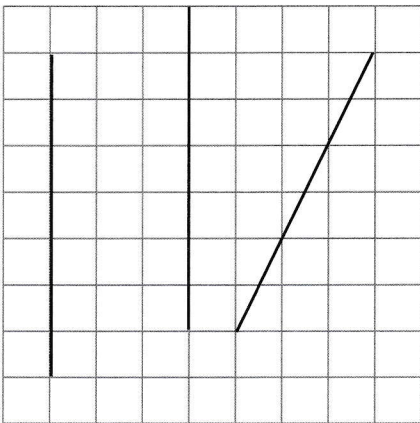


1 Coche sous les cases si les droites sont parallèles.



2 Repasse en rouge les droites parallèles.



3 Lis les consignes et trace.

1. Trace une droite parallèle à la droite (a).
2. Trace une droite parallèle à la droite (b).
3. Trace une droite parallèle à la droite (c).

