Prénom : ..... Date : .....

9
x 1

LA MULTIPLICATION

Initiation (01)

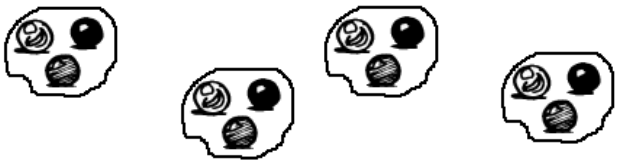

- Combien y a-t-il d'objets ? (Complète suivant l'exemple)

3 + 3 + 3 + 3 =

4 x 3 = 12

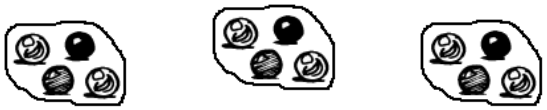

... + ... + ... =

... x ... = ...

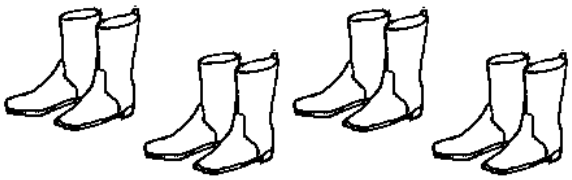

... + ... + ... + ... =

... x ... = ...

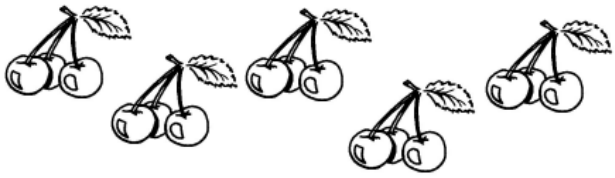

.....

.....

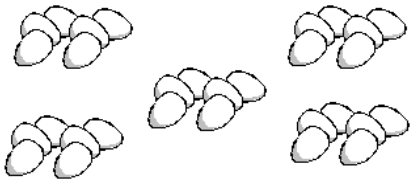

.....

.....

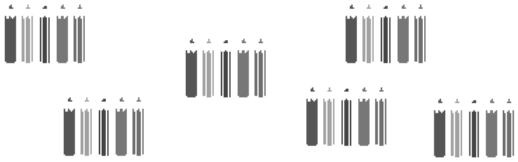

.....

.....

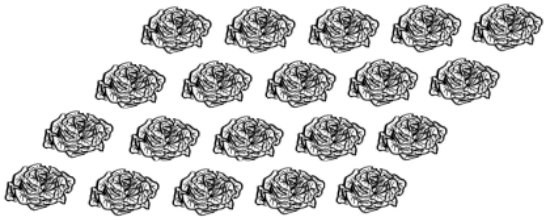

.....

.....

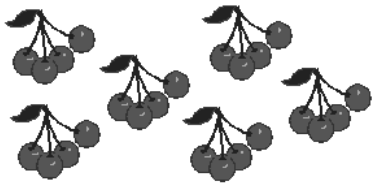

.....

.....

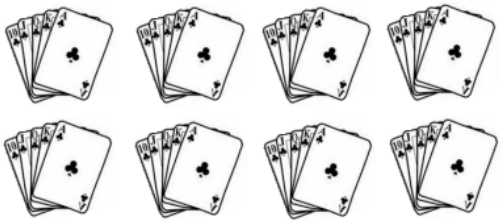

.....

.....

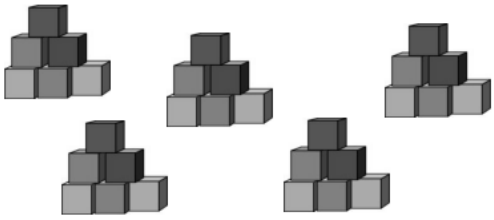

.....

.....